Name: _____ Date: _____

Find the measure of each numbered angle.

5.

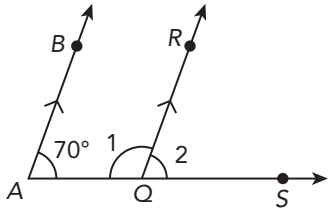

In the diagram, $\overrightarrow{AB}$ is parallel to $\overrightarrow{QR}$.

6.

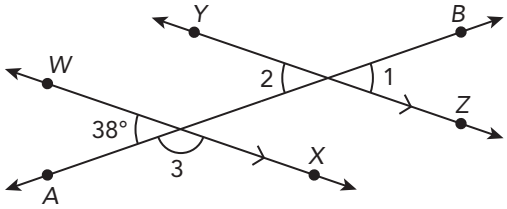

In the diagram, $\overleftrightarrow{WX}$ is parallel to $\overleftrightarrow{YZ}$.

7.

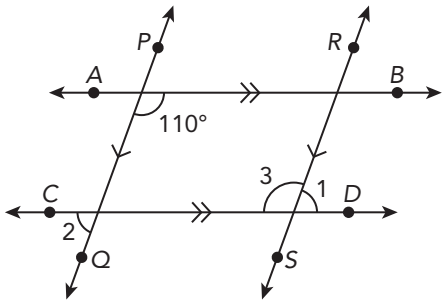

In the diagram, $\overleftrightarrow{AB}$ is parallel to $\overleftrightarrow{CD}$, and $\overleftrightarrow{PQ}$ is parallel to $\overleftrightarrow{RS}$.

© Marshall Cavendish International (Singapore) Private Limited.